Name _____

Algebra • Greater Than

You can compare numbers to find which is greater.

48

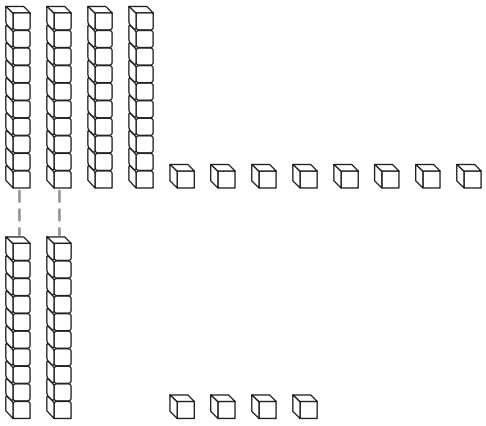

24

48 is greater than 24.

48 > 24

65

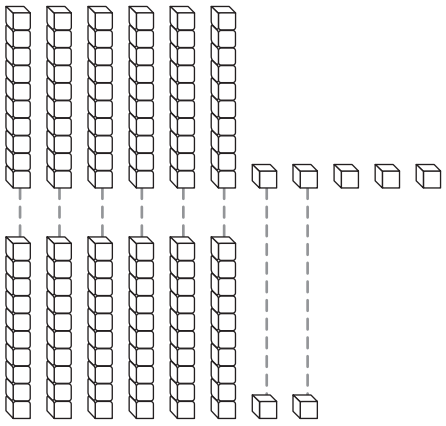

62

65 is greater than 62.

65 > 62

Draw lines to match.
Write the numbers to compare.

1.

43

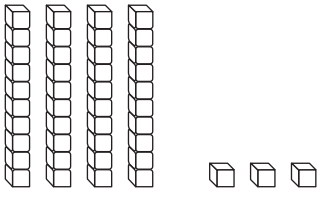

55

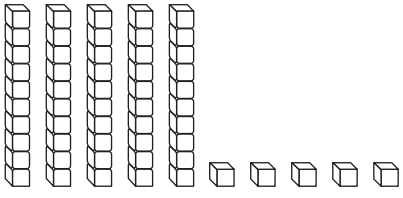

_____ is greater than _____.

_____ > _____

2.

51

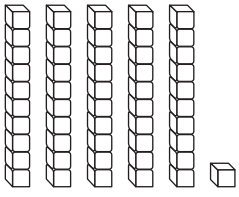

34

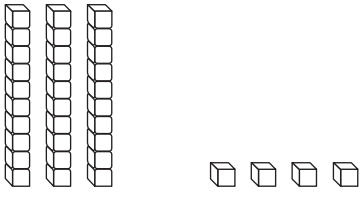

_____ is greater than _____.

_____ > _____

© Houghton Mifflin Harcourt Publishing Company

Name _____

Which Makes It True?

Circle the number that makes the number sentence true.

1. 34 > ___

   33 43

2. ___ > 66

   59 81

3. 21 > ___

   31 13

4. 72 > ___

   75 63

5. ___ > 33

   34 22

6. ___ > 91

   86 98

Writing and Reasoning Write a number that is greater than 98.

_____

© Houghton Mifflin Harcourt Publishing Company

Name _____

Algebra • Less Than

You can compare numbers to find which is less.

23

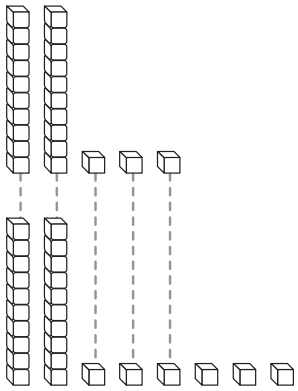

26

23 is less than 26.

23 < 26

65

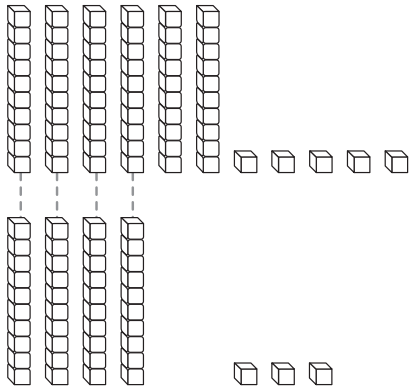

43

43 is less than 65.

43 < 65

Draw lines to match.
Write the numbers to compare.

1.

37

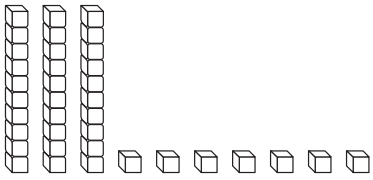

31

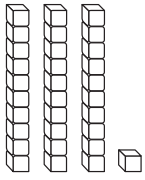

_____ is less than _____.

_____ < _____

2.

74

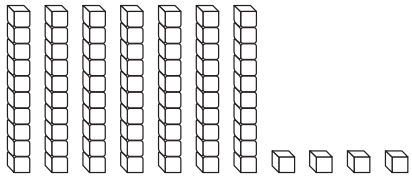

44

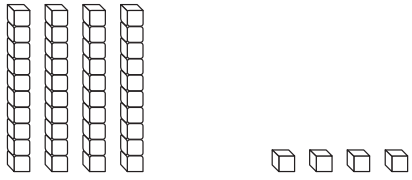

_____ is less than _____.

_____ < _____

© Houghton Mifflin Harcourt Publishing Company

Name _____

Which Is Less?

Read the sentence. Circle true or false. Then write the numbers to make the comparison true.

1. Eric said 66 is less than 51.

true
(false)

51 < 66

2. Dan said 44 is less than 46.

true
false

____ < ____

3. Anna said 81 is less than 77.

true
false

____ < ____

4. Shanta said 90 is less than 70.

true
false

____ < ____

5. Lars said 22 is less than 33.

true
false

____ < ____

6. Kerry said 49 is less than 24.

true
false

____ < ____

Math Journal **Writing and Reasoning** Write four numbers that are less than 61.

© Houghton Mifflin Harcourt Publishing Company

Name _____

Algebra • Use Symbols to Compare

You can use symbols to compare numbers.

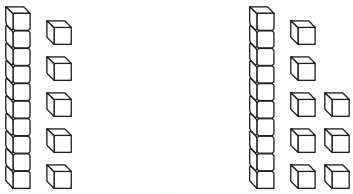

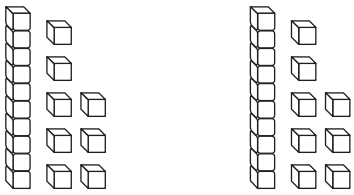

15 < 18

This symbol means **is less than.**

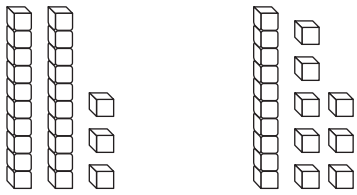

18 = 18

This symbol means **is equal to.**

23 > 18

This symbol means **is greater than.**

Write >, <, or =. Complete the sentence.

1.

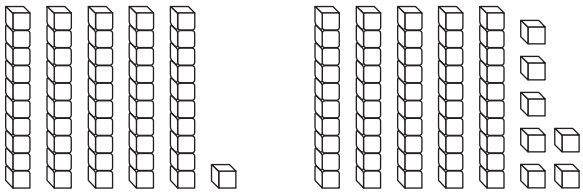

51 < 57

51 is less than 57.

2.

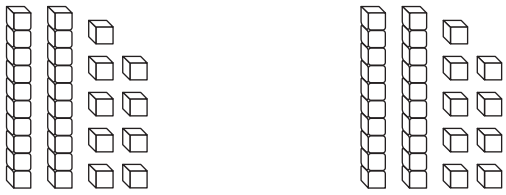

29 ◯ 29

29 _____ 29.

3.

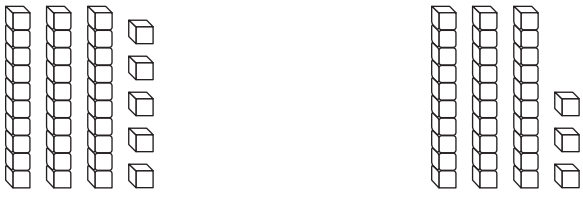

35 ◯ 33

35 _____ 33.

4.

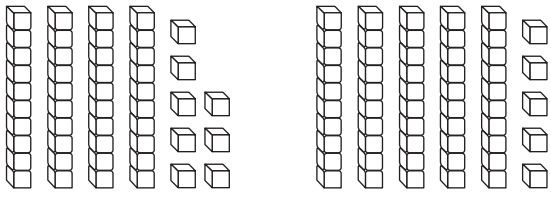

48 ◯ 55

48 _____ 55.

© Houghton Mifflin Harcourt Publishing Company

Name _____

I Spy Symbols

Look at the glasses. Write the numbers and <, >, or =.

1. 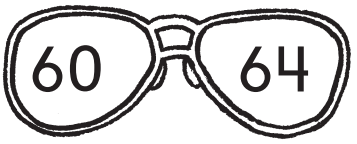

60 < 64

2. 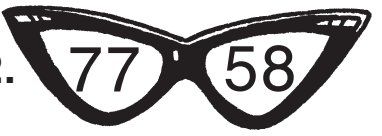

_____ ◯ _____

3. 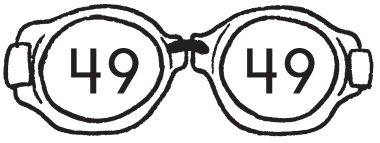

_____ ◯ _____

4. 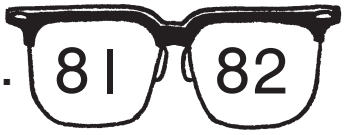

_____ ◯ _____

5. 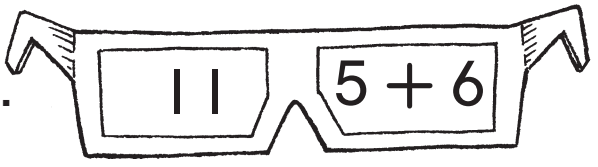

_____ ◯ _____

6. 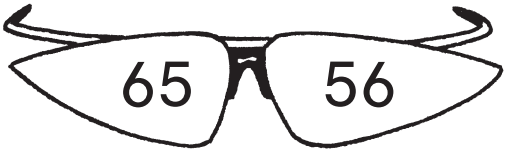

_____ ◯ _____

Write numbers to make each sentence true.

7. 88 < ____

8. ____ = 55

9. ____ > 75

10. ____ > 41

Math Journal Writing and Reasoning

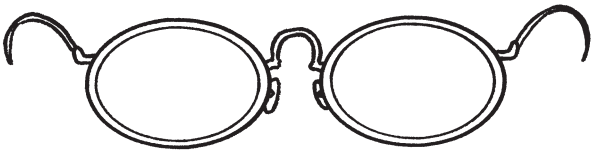

Write your own problem.

© Houghton Mifflin Harcourt Publishing Company

Name _____

Problem Solving • Compare Numbers

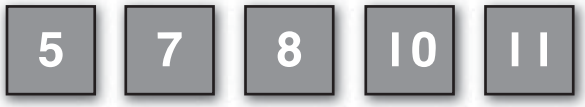

Anthony has the number cards shown. He gives away the cards with numbers less than 6 or greater than 9. Which cards does Anthony have now?

Unlock the Problem

What do I need to find?	What information do I need to use?
the number cards that Anthony has now	number cards < 6 or > 9.

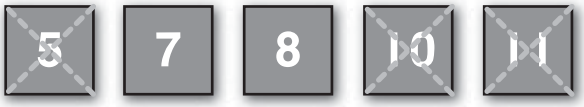

Show how to solve the problem.

THINK
Cross out the numbers Anthony gives away.

Anthony has number cards 7 and 8.

Make a model to solve.

1.

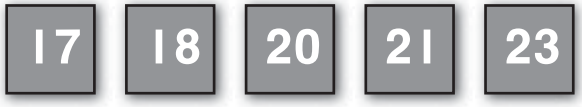

Emily has the number cards shown. She gives away the cards with numbers less than 19 or greater than 22. Which cards does she have now?

Emily has _____ and _____.

© Houghton Mifflin Harcourt Publishing Company

Name _____

Paw Prints

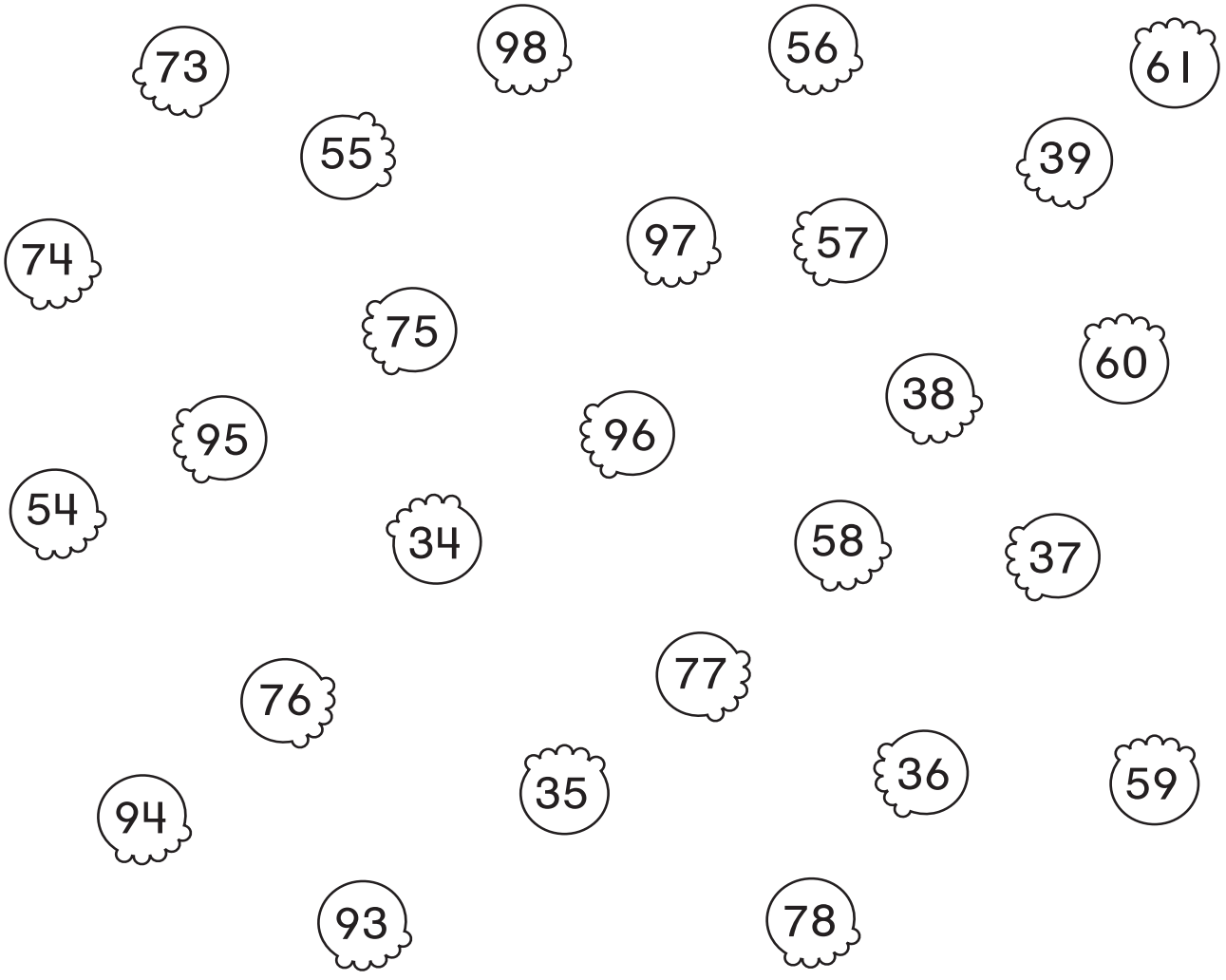

Color the numbers that are less than 50 (Purple).
Color the numbers that are greater than 70 (Yellow).

Writing and Reasoning Which numbers above are both greater than 50 and less than 70?

_____

_____

© Houghton Mifflin Harcourt Publishing Company

Name _____

10 Less, 10 More

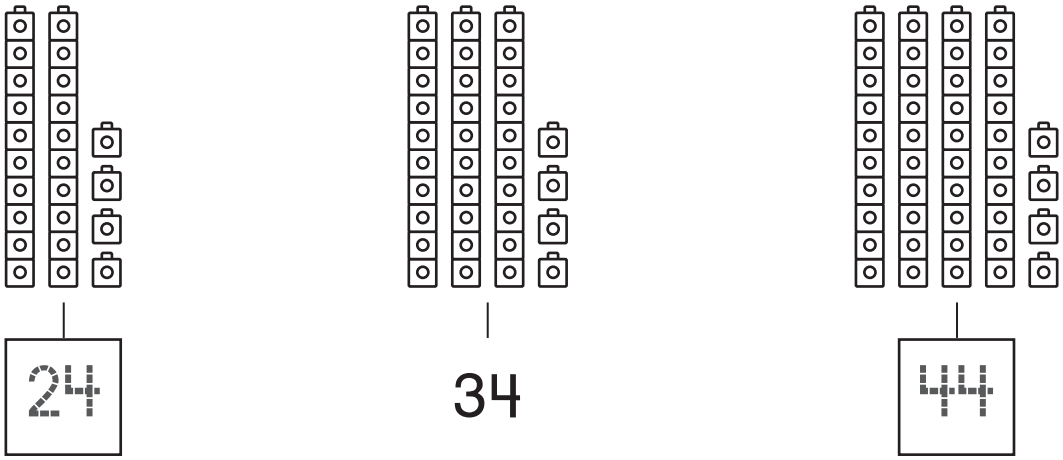

24 is 10 less than 34.

44 is 10 more than 34.

Write the numbers that are 10 less and 10 more.

1.

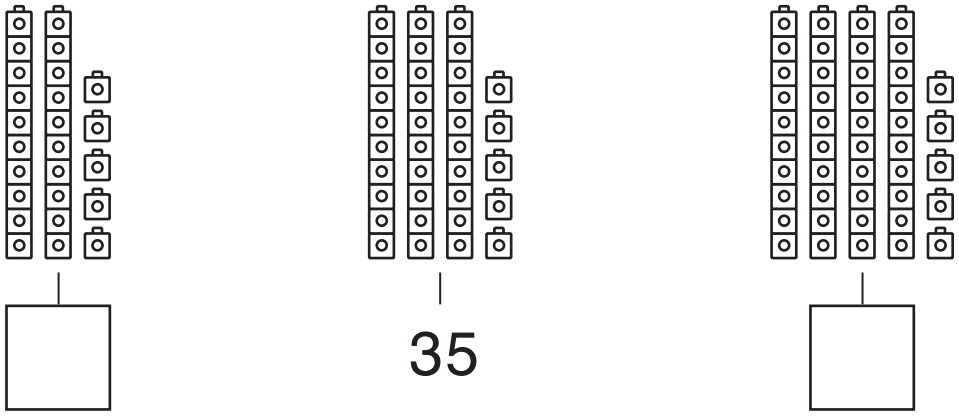

2.

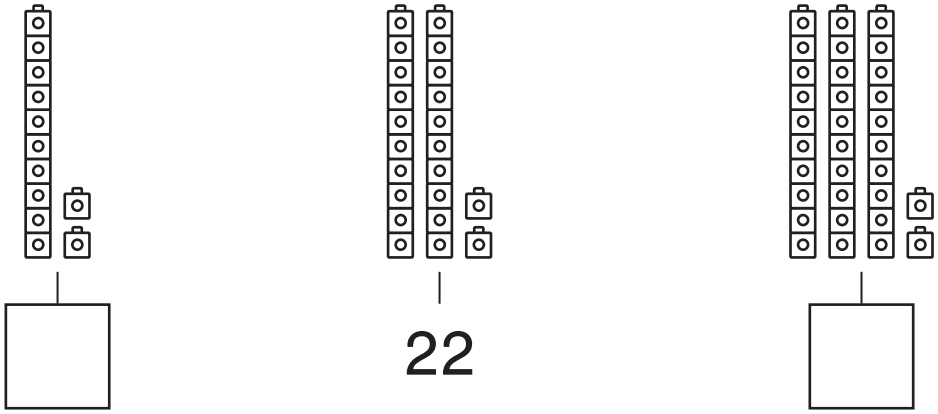

© Houghton Mifflin Harcourt Publishing Company

Name _____

What Is My Number?

Read the riddle. Write the number.

1. 47 is 10 less than my number.
   67 is 10 more than my number.
   What is my number? _____

2. 75 is 10 more than my number.
   55 is 10 less than my number.
   What is my number? _____

3. 71 is 10 less than my number.
   What is my number? _____

4. 100 is 10 more than my number.
   What is my number? _____

5. My number is 10 more than 88.
   What is my number? _____

6. My number is 10 less than 10.
   What is my number? _____

Math Journal **Writing and Reasoning** Write your own riddle.

_____

_____

© Houghton Mifflin Harcourt Publishing Company